Name:_____

Modeling Division Centers

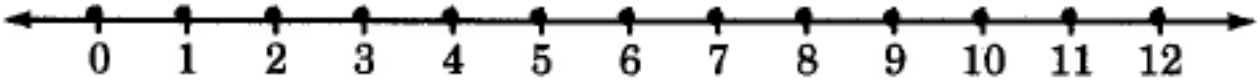

Question 1	What Do You Know?	Model with a Picture	Model with an Array
12 cookies are divided evenly among 3 boys. How many cookies does each boy get?			
	What Do You Need to Know?		

Model with a Number Line

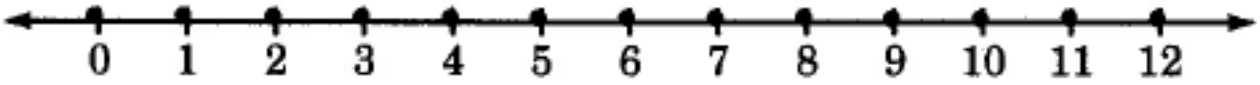

Question 2	What Do You Know?	Model with a Picture	Model with an Array
I have 12 apples and 4 friends divide them evenly. How many apples does each friend get?			
	What Do You Need to Know?		

Model with a Number Line

Name:_____

Modeling Division Centers

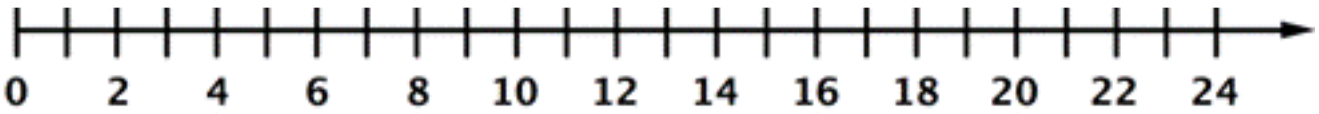

Question 3	What Do You Know?	Model with a Picture	Model with an Array
Robert plans to read 24 books during his vacation. His vacation is 4 weeks long. How many books does Robert plan to read each week?			
	What Do You Need to Know?		

Model with a Number Line

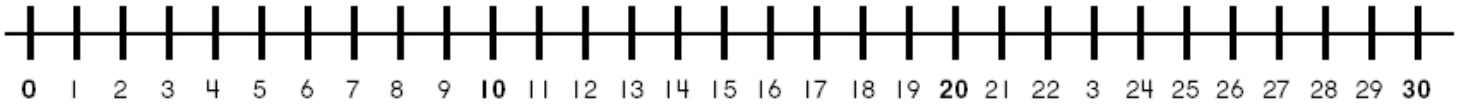

Question 4	What Do You Know?	Model with a Picture	Model with an Array
Michael gave 30 balloons to his friends, with each getting the same number. He has 6 friends. How many balloons did he give to each friend?			
	What Do You Need to Know?		

Model with a Number Line